TASK **4.9**

1.

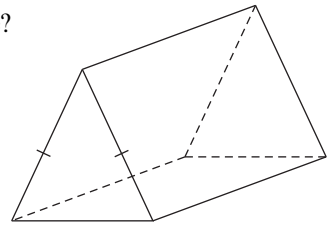

How many planes of symmetry does this triangular prism have?

2. Draw each shape below and show one plane of symmetry.

a

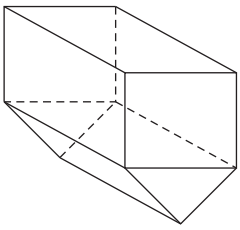

b

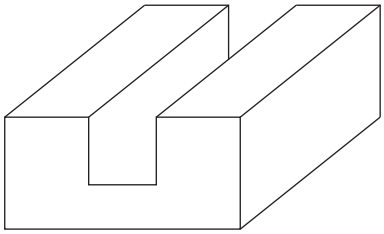

c

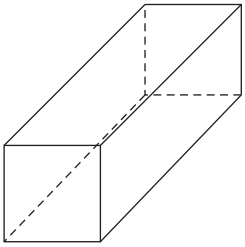

d

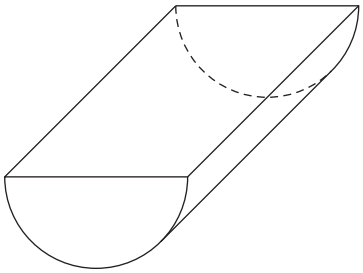

3.

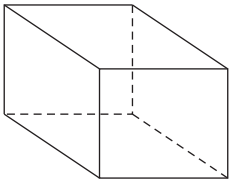

How may planes of symmetry does a cube have?