TASK **4.6**

Remember

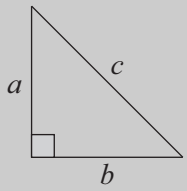

Pythagoras says
$a^2 + b^2 = c^2$

You will need a calculator. Give your answers correct to 2 d.p. where necessary. The units are cm.

1.

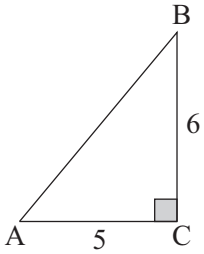

Find the length AB.

2.

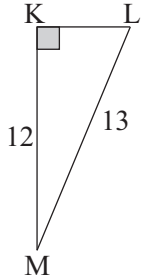

Find the length KL.

3. Find the length x.

a

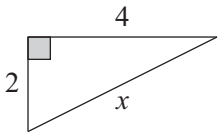

b

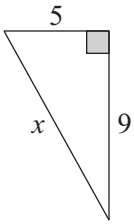

c

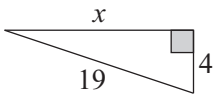

d

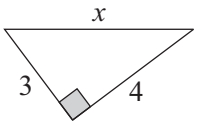

e

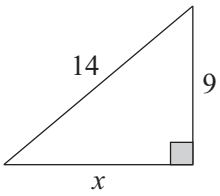

f

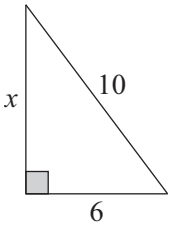

4.

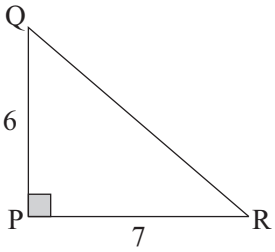

Find the length QR.

5.

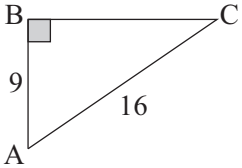

Find the length BC.