TASK **4.12**

In Questions **1** to **3**, find x.

1.

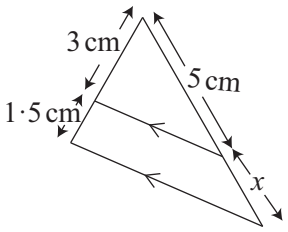

2.

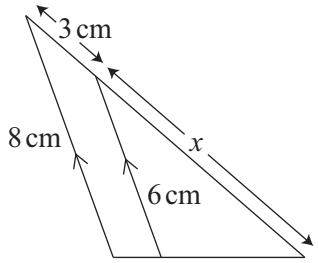

3.

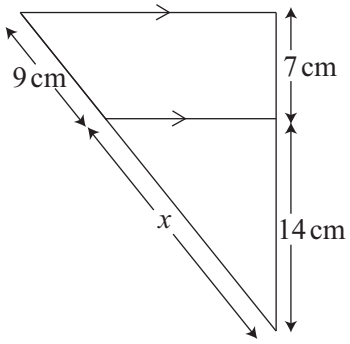

4.

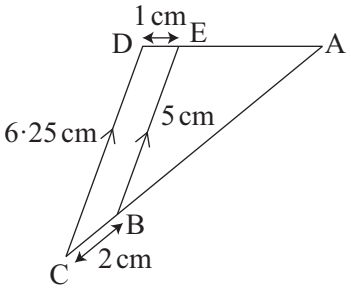

Find AB and AE.

5.

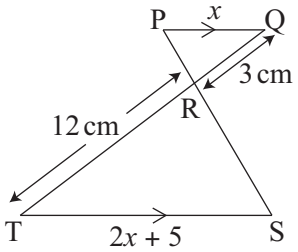

a *Explain* why triangles PQR and STR are similar.

b Find the length of ST.

6.

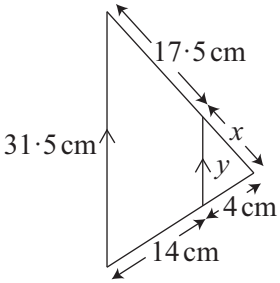

Find x and y.

7.

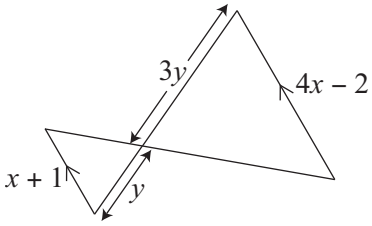

Find x.

8.

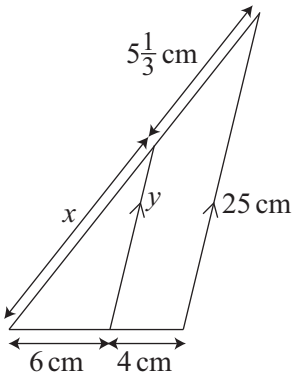

Find x and y.